Name: _____

## Favorite flower bar graph

A group of kids voted for their favorite flowers.

Create a bar graph and answer the questions.

| Type of flower | Number of votes |
|---|---|
| 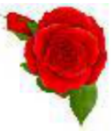 Rose | 4 |
| 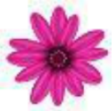 Daisy | 2 |
| 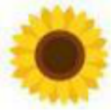 Sunflower | 6 |

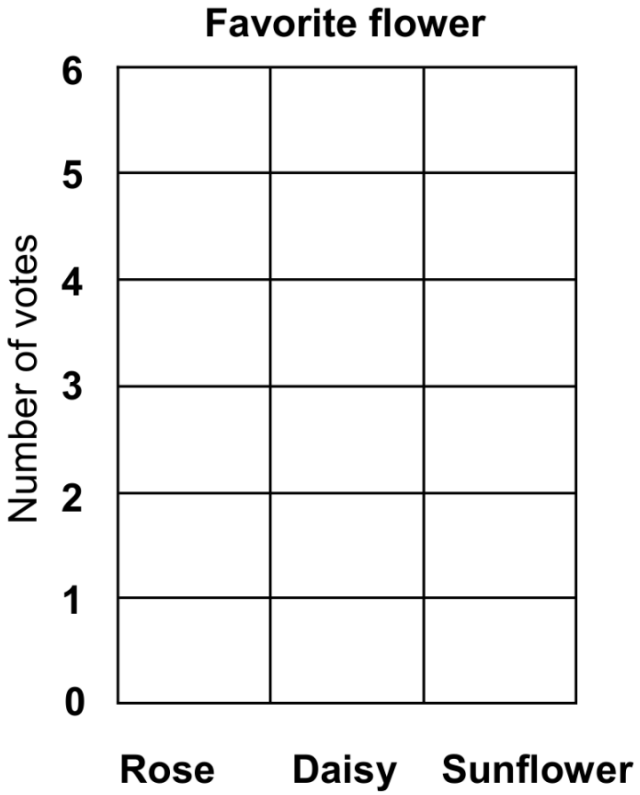


1. Which flower got the most votes? _____

2. Which flower got the fewest votes? _____

3. How many more votes did the rose have than the daisy? _____

4. How many votes were there in all? _____