FAITH THINKERS
Traditional Arithmetic & Logic

Name: _____

Elapsed time - forward and backwards

Draw the clock hands to show the time it was or will be.

1.

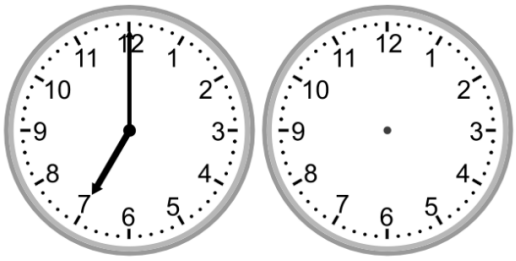

What time will it be in 5 hours?

2.

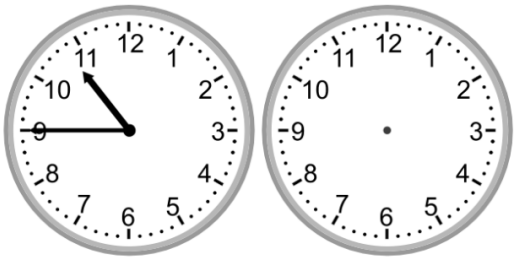

What time was it 1 hour ago?

3.

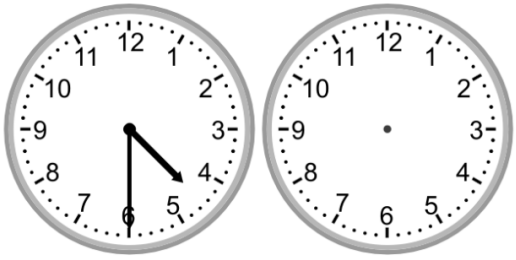

What time will it be in 3 hours 30 minutes?

4.

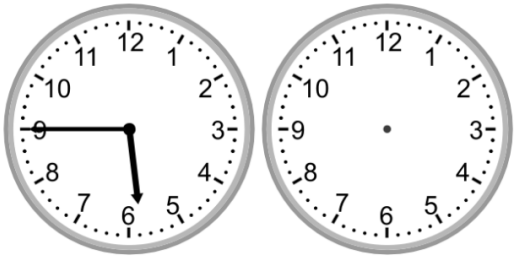

What time was it 4 hours 15 minutes ago?

5.

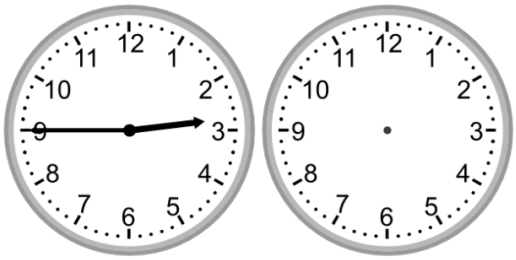

What time will it be in 2 hours 45 minutes?

6.

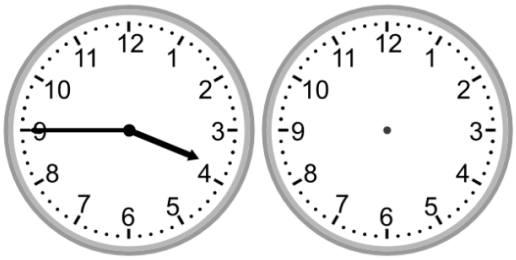

What time was it 5 hours ago?