FAITH THINKERS
Traditional Arithmetic & Logic

Name: _____

Perimeters of rectangular shapes

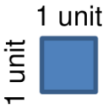

If each of the square is 1 unit by 1 unit (shown below), find the perimeter for the shapes shown below.

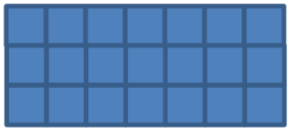	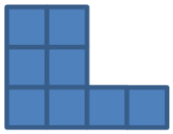
_____	_____
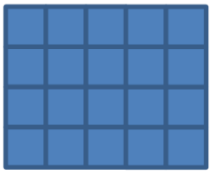	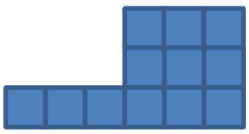
_____	_____
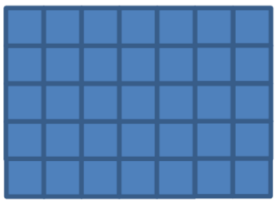	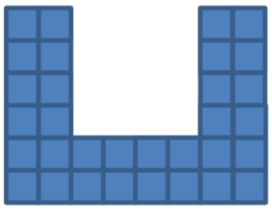
_____	_____
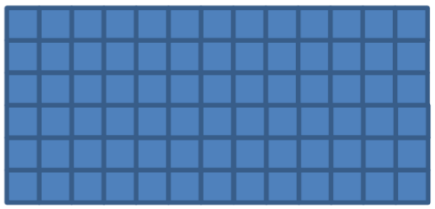	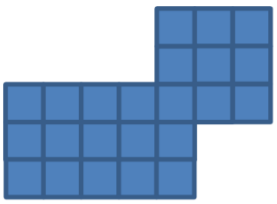
_____	_____