FAITH THINKERS
Traditional Arithmetic & Logic

Name: _____

Fractions of a group or set

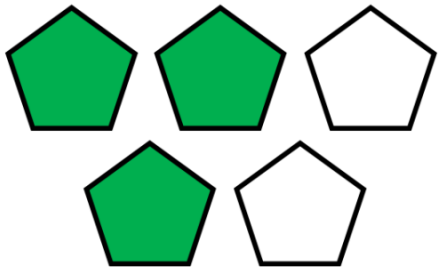

What fraction of the pentagons are green?

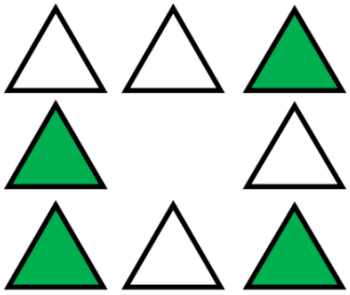

What fraction of the triangles are green?

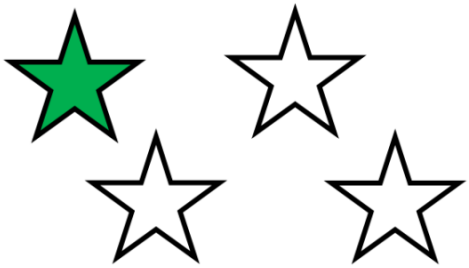

What fraction of the stars are white?

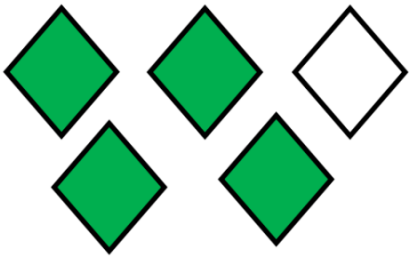

What fraction of the diamonds are green?

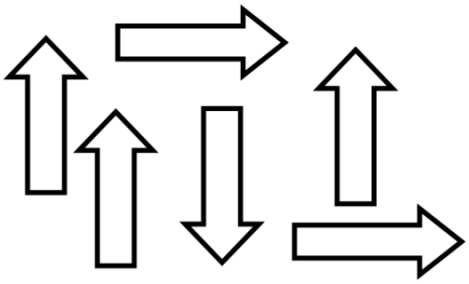

What fraction of the arrows point up?

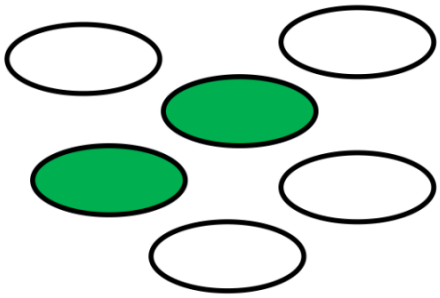

What fraction of the ovals are green?