FAITH THINKERS
Traditional Arithmetic & Logic

Name: _____

Addition equations

Count the circles. Write the numbers and find the sum.

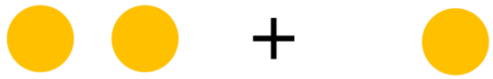	+		____	+	____	= ____
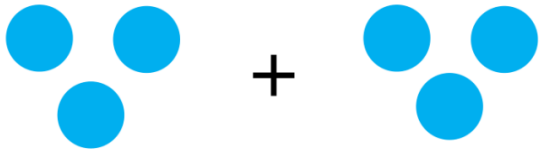	+		____	+	____	= ____
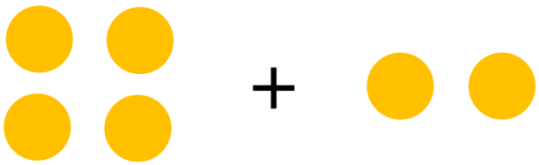	+		____	+	____	= ____
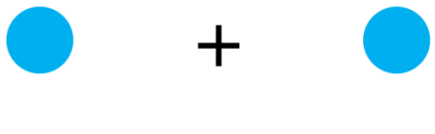	+		____	+	____	= ____
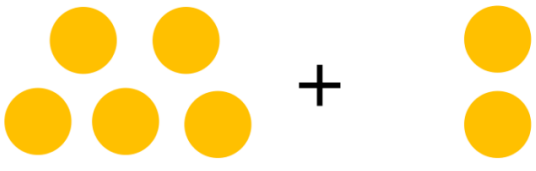	+		____	+	____	= ____
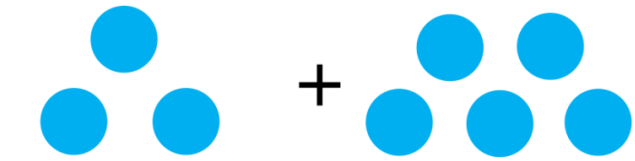	+		____	+	____	= ____