FAITH THINKERS
Traditional Arithmetic & Logic

Name: _____

Comparing fractions

Compare the fractions with the help of the pictures shown on the left.

Circle the GREATER fraction.

$\frac{1}{7}$ $\frac{1}{7}$ $\frac{1}{7}$ ☐ ☐ ☐ ☐ $\frac{1}{7}$ $\frac{1}{7}$ $\frac{1}{7}$ $\frac{1}{7}$ ☐ ☐ ☐	$\frac{3}{7}$	$\frac{4}{7}$
$\frac{1}{4}$ ☐ ☐ ☐ $\frac{1}{8}$ $\frac{1}{8}$ $\frac{1}{8}$ ☐ ☐ ☐ ☐ ☐	$\frac{1}{4}$	$\frac{3}{8}$
$\frac{1}{9}$ $\frac{1}{9}$ $\frac{1}{9}$ $\frac{1}{9}$ $\frac{1}{9}$ ☐ ☐ ☐ ☐ $\frac{1}{3}$ $\frac{1}{3}$ ☐	$\frac{5}{9}$	$\frac{2}{3}$
$\frac{1}{6}$ $\frac{1}{6}$ $\frac{1}{6}$ $\frac{1}{6}$ $\frac{1}{6}$ ☐ $\frac{1}{2}$ ☐	$\frac{5}{6}$	$\frac{1}{2}$
$\frac{1}{10}$ $\frac{1}{10}$ $\frac{1}{10}$ $\frac{1}{10}$ $\frac{1}{10}$ $\frac{1}{10}$ $\frac{1}{10}$ ☐ ☐ ☐ $\frac{1}{5}$ $\frac{1}{5}$ $\frac{1}{5}$ ☐ ☐	$\frac{7}{10}$	$\frac{3}{5}$