FAITH THINKERS
Traditional Arithmetic & Logic

Name: _____

Elapsed time - one hour

Draw the clock hands to show the time it will be after one hour.

1.

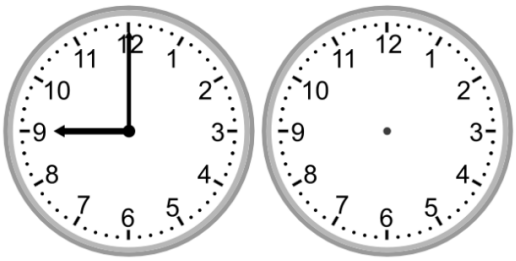

What time will it be in 1 hour?

2.

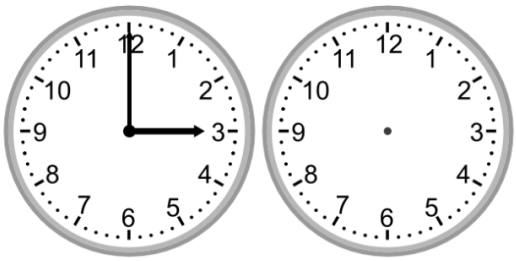

What time will it be in 1 hour?

3.

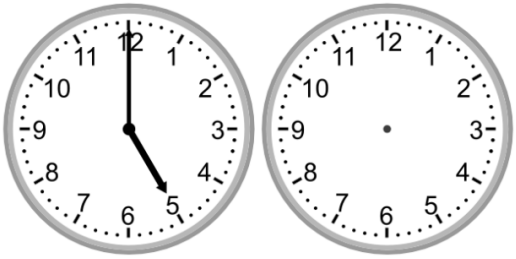

What time will it be in 1 hour?

4.

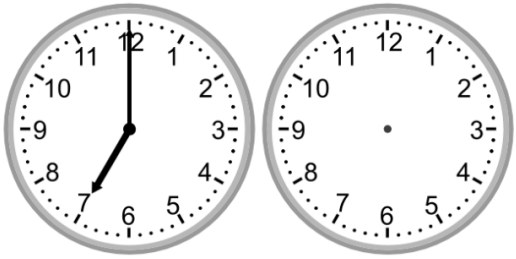

What time will it be in 1 hour?

5.

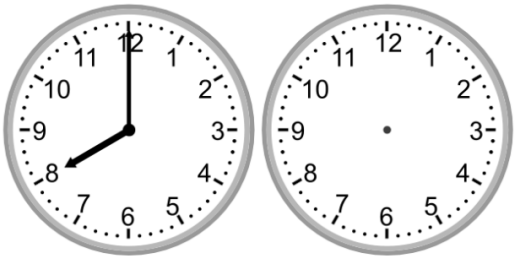

What time will it be in 1 hour?

6.

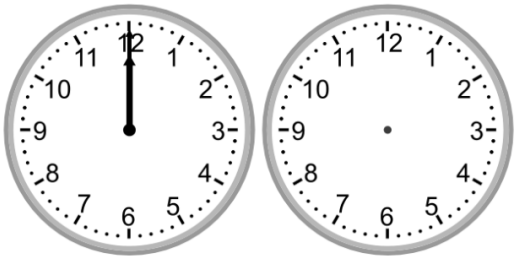

What time will it be in 1 hour?