FAITH THINKERS
Traditional Arithmetic & Logic

Name: _____

Area of shapes

Grade 6 Geometry Worksheet

All dimensions shown are inches. Find the areas in square inches.

1)

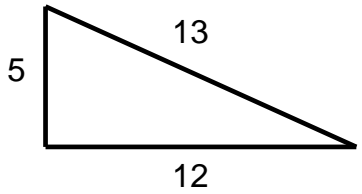

2)

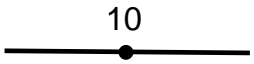

3)

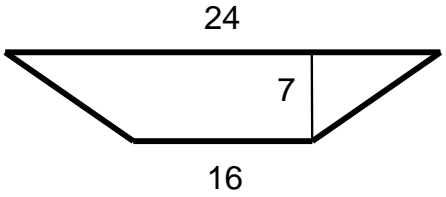

4)

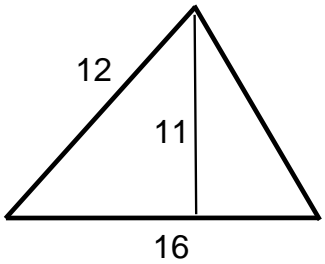

5)

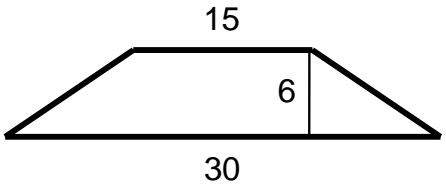

6)

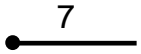

7)

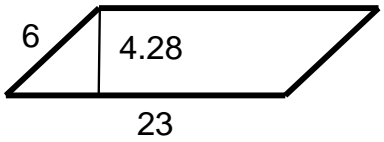

8)

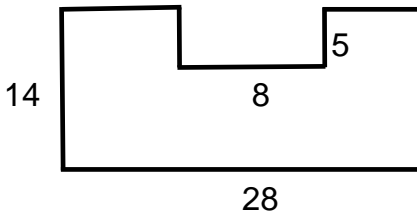