Name: _____

Using a ruler to measure lengths in cm

Measure the objects and record the lengths.

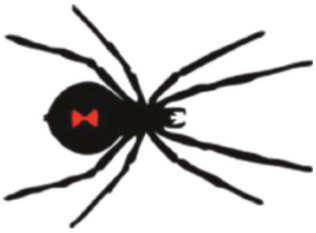

___cm

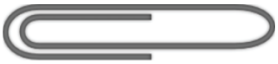

___cm

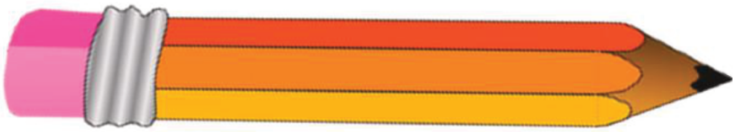

___cm

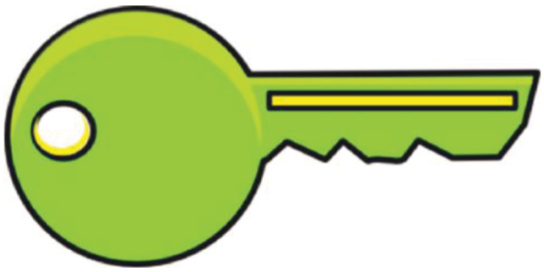

___cm

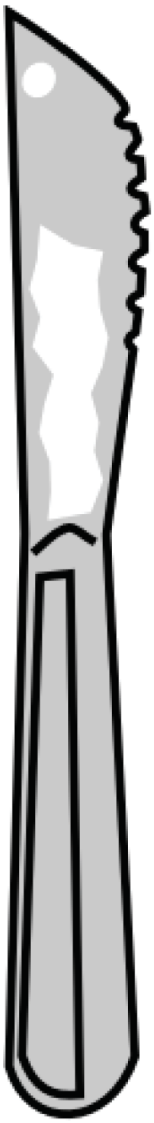

___cm