FAITH THINKERS
Traditional Arithmetic & Logic

Name: _____

## Count the pumpkins and circle the correct number.

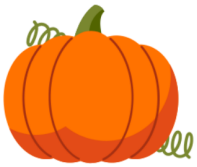

1 5 6

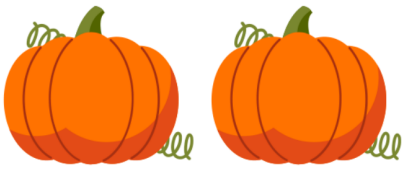

4 3 2

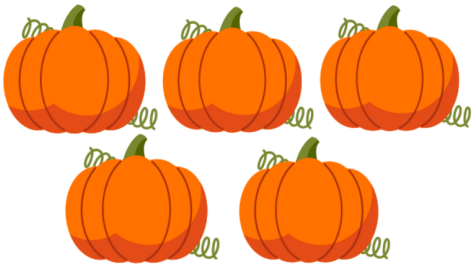

2 5 3

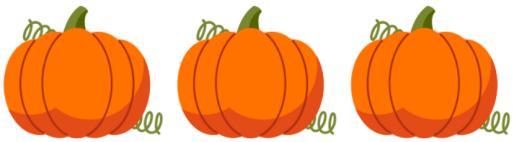

3 1 4

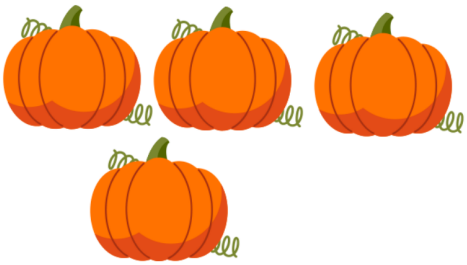

3 2 4