FAITH THINKERS
Traditional Arithmetic & Logic

Name: _____

Counting and combining (1-20)

Count the birds. Fill in the blanks. How many birds in all?

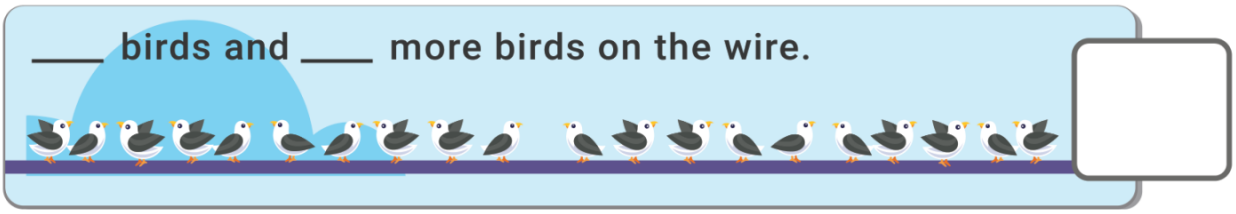

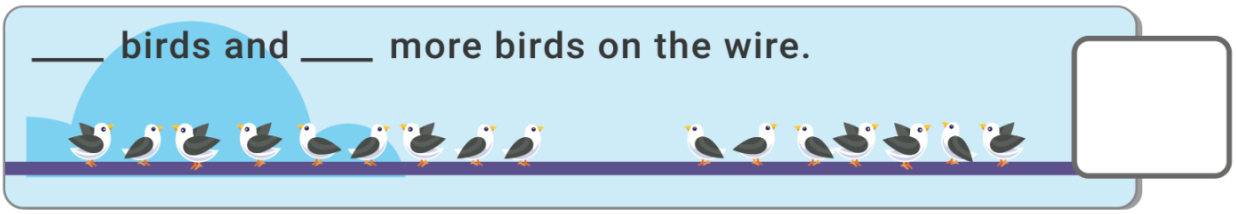

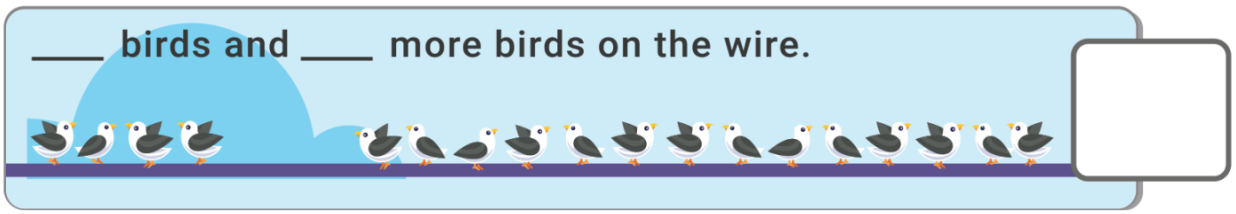

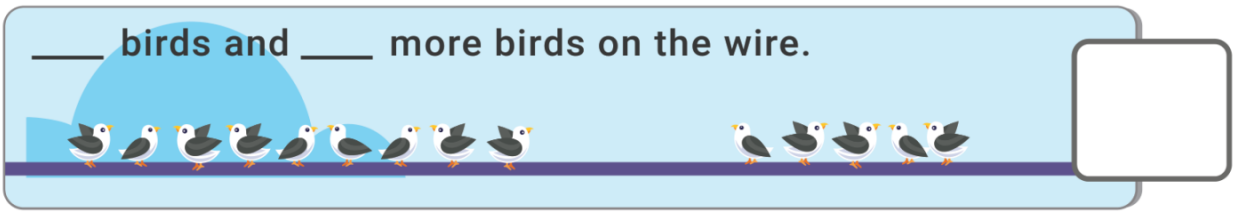

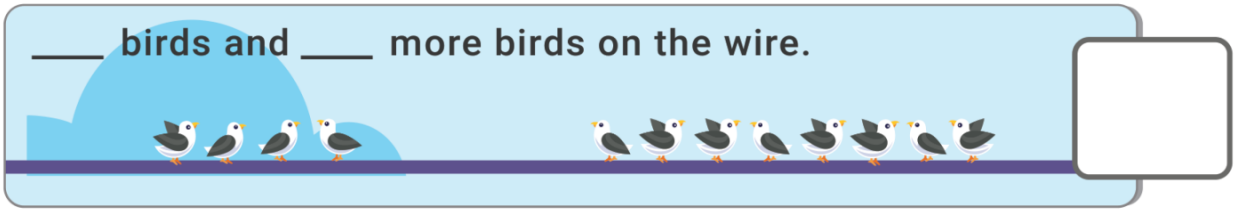