Name: _____

Area of a rectangle

Grade 2 Geometry Worksheet

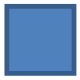 = 1 cm ^{2}

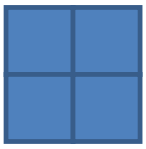 _____	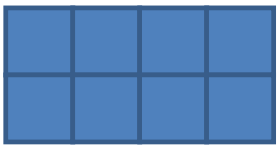 _____
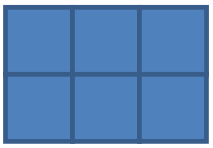 _____	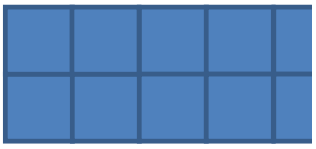 _____
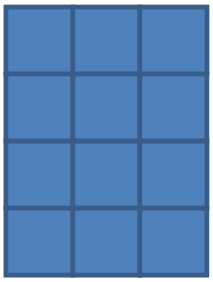 _____	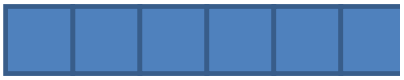 _____