FAITH THINKERS
Traditional Arithmetic & Logic

Name: _____

Fractions of a group or set

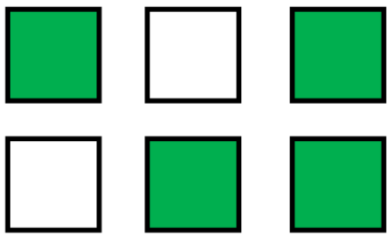

What fraction of the squares are white?

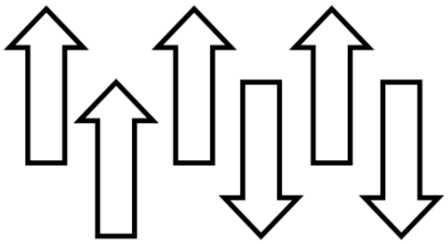

What fraction of the arrows point up?

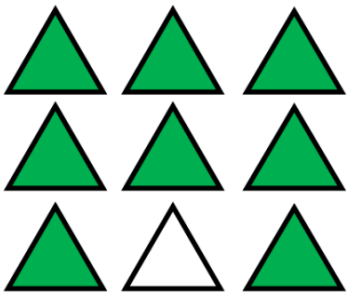

What fraction of the triangles are green?

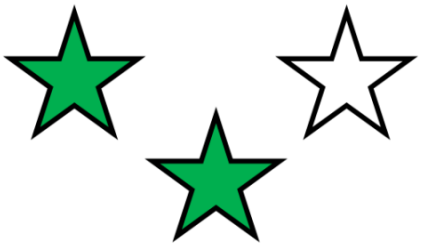

What fraction of the stars are white?

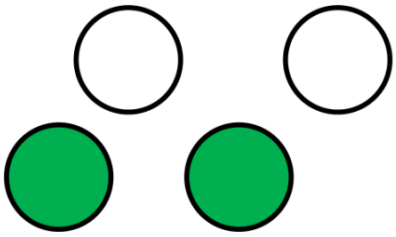

What fraction of the circles are green?

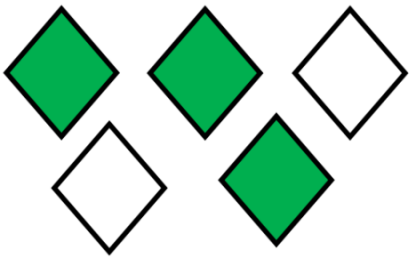

What fraction of the diamonds are green?