FAITH THINKERS
Traditional Arithmetic & Logic

Name: _____

KINDERGARTEN MASTERY

Quarter 3 • Numerals & Ordering

Objective: *Show what you can do on your own.*

DO THIS Work on your own. Do your best thinking.

COUNT AND WRITE Write the number for each group.

1 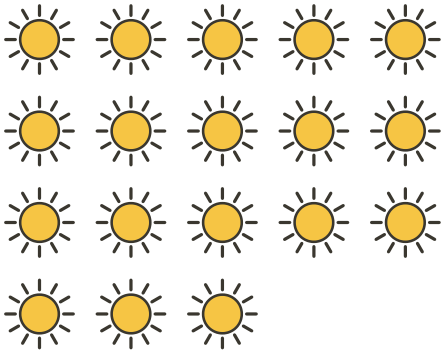 → ☐

2 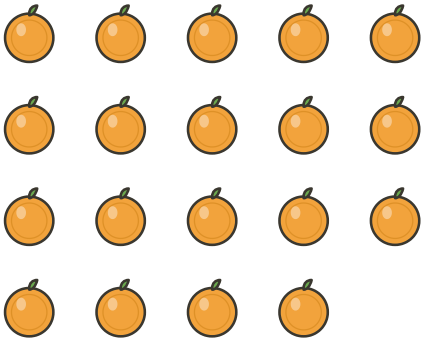 → ☐

3 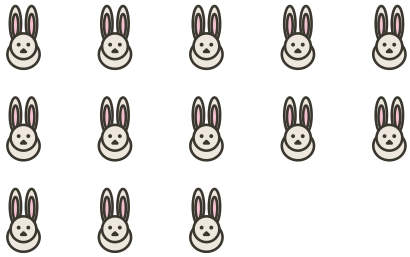 → ☐

4 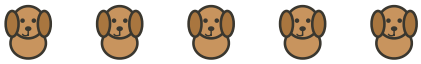 → ☐

CIRCLE THE NUMBER Circle the matching number.

1 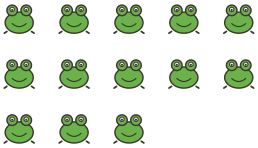 7 18 20

2 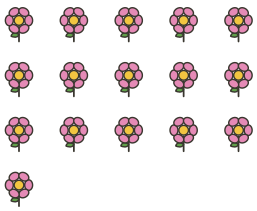 16 18 20

3 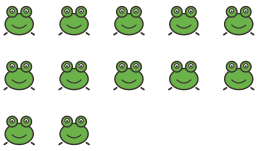 4 10 18

4 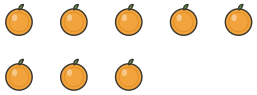 4 16 20

FAITH THINKERS
Traditional Arithmetic & Logic

Name: _____

TEACHER EDITION

KINDERGARTEN MASTERY

Quarter 3 • Numerals & Ordering

Objective: *Show what you can do on your own.*

DO THIS Work on your own. Do your best thinking.

COUNT AND WRITE Write the number for each group.

1. 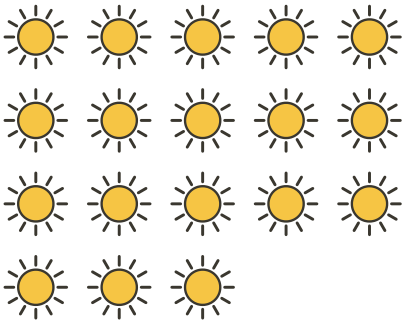 → 18

2. 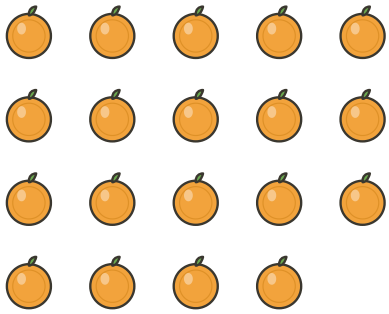 → 19

3. 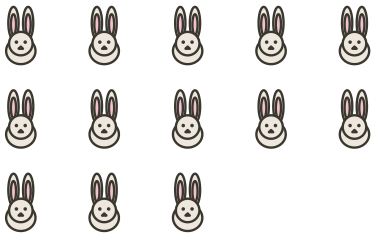 → 13

4. 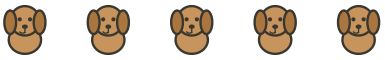 → 5

CIRCLE THE NUMBER Circle the matching number.

1. 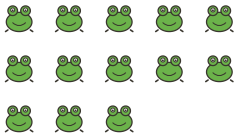 7 18 20

2. 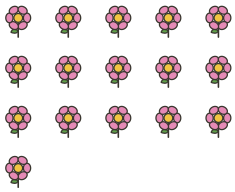 16 18 20

3. 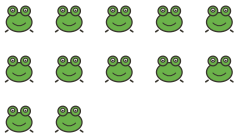 4 10 18

4. 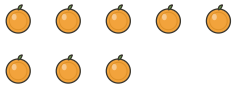 4 16 20

TEACHER NOTES Answer key & guidance

Answers: see page
Common error: Treating the picture and the symbol as unrelated.
Strategy: Link the model to the numeral or equation aloud.
Prompt: "Show me how you know."