FAITH THINKERS
Traditional Arithmetic & Logic

Name: _____

# Classifying angles

Grade 3 Geometry Worksheet

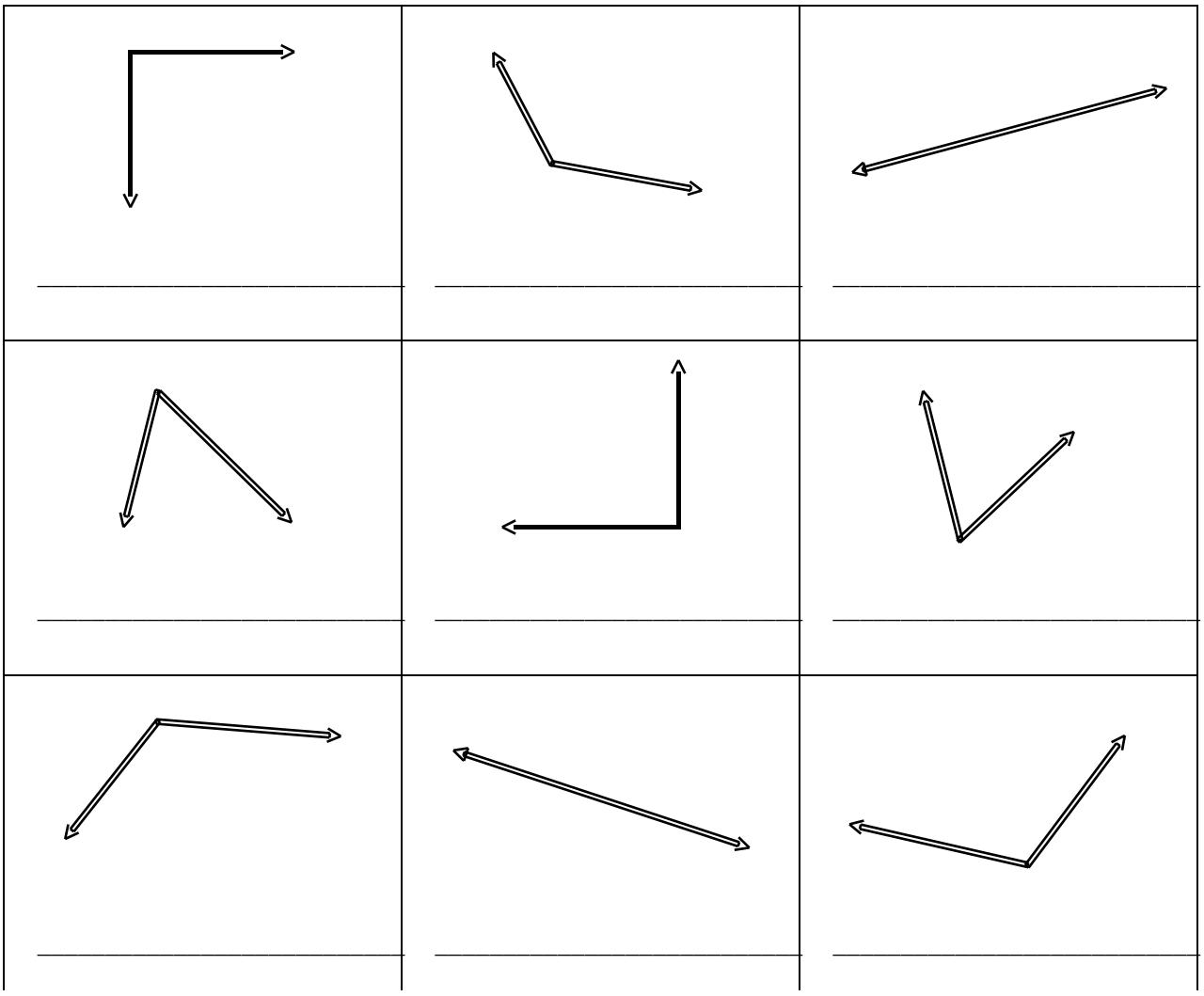

Write "straight", "right", "acute" or "obtuse" below each angle.

Straight Right Acute Obtuse